Ankit

Series JSR

CBSE BOARD PAPER MARCH 2016 SCIENCE

Delhi Region

JSUNIL TUTORIAL Chase Excellence

Code No. 31/1

SUMMATIVE ASSESSMENT - II

SCIENCE

Time allowed : 3 hours *Maximum Marks : 90*

Q1. Write the next homologue of following; C2H4 and C4H6

Q2. Name the part of Bryophyllum where the buds are produced for vegetative propagation.

Q3. List two natural ecosystems.

Q4. State two positions in which a concave mirror produces a magnified image of a given object. List two differences between the two images.

Q5. List four advantages of properly managed watershed management.

Q6. Explain giving example where active involvement of local people lead to efficient management of forest.

Q7. What are covalent compounds? Why are they different from ionic compounds? List their three characteristic properties.

Q8 . When ethanol reacts with ethanoic acid in the presence of conc. H2 SO4 , a substance with fruity smell is produced. Answer the following:

(i) State the class of compounds to which the fruity smelling compounds belong. Write the chemical equation for the reaction and write the chemical name of the product formed. (ii) State the role of conc. H2 SO4 in the reaction.

Q9. Calcium is an element with atomic number 20. Stating reason, answer each of the following questions:

(i) Is calcium a metal or a non-metal? (ii) Will its atomic radius be larger or smaller than that of potassium with atomic number 19? (iii) Write the formula of its oxide.

Q10 : An element 'M' with electronic configuration (2, 8, 2) combines separately with ($NO3^{-1}$) , (SO_4^{-2}) and ($PO4^{-3}$) radicals. Write the formula of the three compounds so formed. To which group and period of the Modern Periodic Table does the element 'M' belong? Will 'M' form covalent or ionic compounds? Give reason to justify your answer.

Q11 . How do organisms, whether reproduced asexually or sexually maintain a constant chromosome number through several generations? Explain with the help of suitable example.

Q12

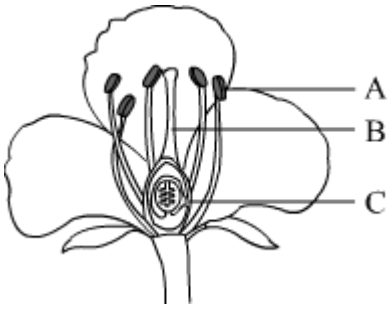

.Name the parts A, B and C shown in the following diagram and state one function of each.

Q13. Suggest three contraceptive methods to control the size of human population, which is essential for the health and prosperity of a country. State the basic principle involved in each.

Q14. In one of his experiments with pea plants, Mendel observed that when a pure tall pea plant is crossed with a pure dwarf pea plant in the first generation, F , only tall plants appear. (a) What happens to the traits of the dwarf plants in this case? (b) When the F -generation plants were self-fertilised, he observed that in the plants of the second generation, F , both tall plants and dwarf plants were present. Why it happened? Explain briefly.

Q15. List three distinguishing features, in tabular form, between acquired traits and the inherited traits.

Q16.

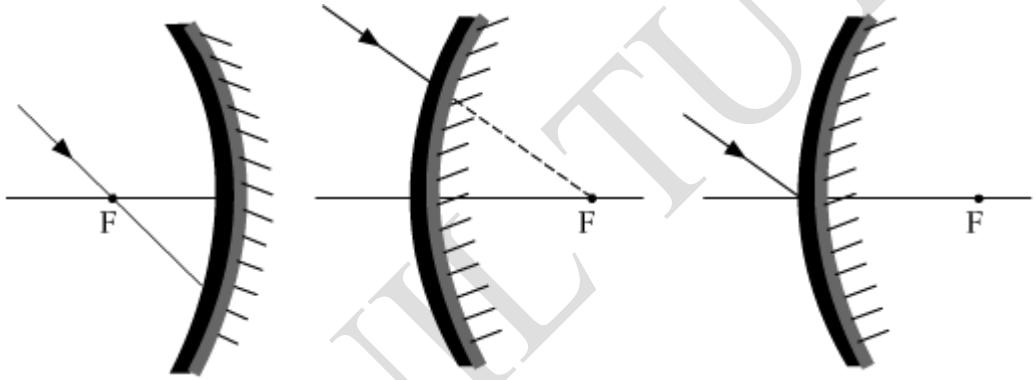

Draw the following diagram in which a ray of light is incident on a concave/convex mirror on your answer sheet. Show the path of this ray, after reflection, in each case.

Q17. Why does the sun appear reddish early in the morning? Will this phenomenon be observed by an observer on the moon? Justify your answer with a reason.

Q18 .Give reason to justify the following:

(a) The existence of decomposers is essential in a biosphere. (b) Flow of energy in a food chain is unidirectional.

Q19. (a) Give a chemical test to distinguish between saturated and unsaturated hydrocarbons.

(b) Name the products formed when ethane burns in the air. Write a balanced chemical equation for the reaction showing the types of energies liberated.

(c) Why is the reaction between methane and chlorine in the presence of sunlight considered a substitution reaction?

JSUNIL TUTORIAL

Q. 21. What is meant by speciation? List four factors that could lead to speciation. Which of them cannot be a major factor in the speciation of a self-pollinating plant species. Give reason to justify your answer.

Q 22 . (a) Define the following terms in the context of spherical mirrors: (i) Pol e (ii) Centre of curvature (iii) Principal axis (iv) Principal focus (b) Draw ray diagrams to show the principal focus of a (i) concave mirror (ii) convex mirror

(c)

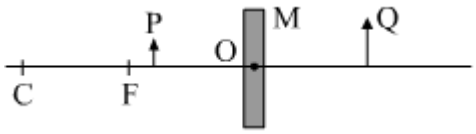

Consider the following diagram in which M is a mirror and P is an object and Q is its magnified image formed by the mirror.

State the type of the mirror M and one characteristic property of the image Q.

Q22. Q23. (a) Draw a ray diagram to show the formation of an image by a convex lens when an object is placed in front of the lens between its optical centre and principal focus.

(b) In the above ray diagram, mark the object distance (u) and the image distance (v) with their proper signs (+ve or –ve as per the new Cartesian sign convention) and state how these distances are related to the focal length (f) of the convex lens in this case.

(c) Find the power of a convex lens which forms a real and inverted image of magnification –1 of an object placed at a distance of 20 cm from its optical centre.

Q24. (a) Write the function of each of the following parts of the human eye: Cornea; iris; crystalline lens; ciliary muscles

(b) Millions of people in the developing countries of the world are suffering from corneal blindness. These persons can be cured by replacing the defective cornea with the cornea of a donated eye. A charitable society of your city has organised a campaign in your neighbourhood in order to create awareness about this fact. If you are asked to participate in this mission, how would you contribute in this noble cause? (i) State the objective of organising such campaigns.

(ii) List two arguments which you would give to motivate the people to donate their eyes after death.

(iii) List two values which are developed in the persons who actively participate and contribute in such programmes.

Q.25. Which of the following sets of materials can be used for conducting a saponification reaction for the preparation of soap? Ans: (b)

(a) Ca(OH)2 and neem oil (b) NaOH and neem oil (c) NaOH and mineral oil (d) Ca(OH) and mineral oil

Q26. A student takes four test tubes marked P, Q, R and S of 25 mL capacity and fills 10 mL of distilled water in each. He dissolves one spoon full of four different salts in each as − KCl in P, NaCl in Q, $CaCl_2$ in R and $MgCl_2$ in S. He then adds about 2 mL of a sample of soap solution to each of the above test tubes. On shaking the contents of each of the test tubes, he is likely to observe a good amount of lather (foam) in the test tubes marked : Ans: (a)

(a) P and Q (b) R and S (c) P, Q and R (d) P, Q and S

Q. 27. Consider the following comments about saponification reactions:

I. Heat is evolved in these reactions.

II. For quick precipitation of soap, sodium chloride is added to the reaction mixtures.

III. Saponification reactions are a special kind of neutralisation reactions.

IV. Soaps are basic salts of longchain fatty acids. Ans: (C)

The correct comments are (a) I, II and III (b) II, III and IV (c) I, II and IV (d) Only I and IV

Q.28. A student has to perform the experiment "To identify the different parts of an embryo of a dicot seed." Select from the following an appropriate group of seeds: Ans: (d)

(a) Pea, gram, wheat (b) Red kidney bean, maize, gram

(c) Maize, wheat, red kidney bean (d) Red kidney bean, pea, gram

Q.29.Which of the following is a correct set of homologous organs? Ans: (a)

(a) Forelimbs of frog, bird and lizard (b) Spine of cactus and thorn of bougainvillea

(c) Wings of bat and wings of butterfly (d) Wings of a bird and wings of a bat

Q30 . A student obtained a sharp image of a candle flame placed at the distant end of the laboratory table on a screen using a concave mirror to determine its focal length. The teacher suggested him to focus a distant building, about 1 km away from the laboratory, for getting more correct value of the focal length. In order to focus the distant building on the same screen, the student should slightly move the Ans: (C)

(a) mirror away from the screen (b) screen away from the mirror

(c) screen towards the mirror (d) screen towards the building

Q31. To determine the approximate focal length of the given convex lens by focussing a distant object (say, a sing board), you try to focus the image of the object on a screen. The image you obtain on the screen is always:

(a) erect and laterally inverted (b) erect and diminished

(c) inverted and diminished (d) virtual, inverted and diminished Ans: (C)

Q32

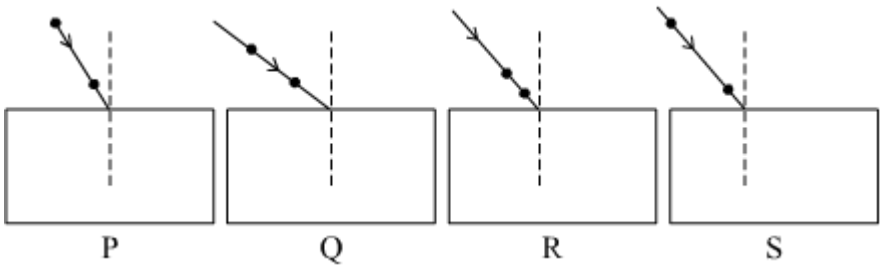

. Select from the following the best experimental setup for tracing the path of a ray of light passing through a rectangular glass slab: Ans: (d)

JSUNIL TUTORIAL

(a) P b) Q (c) R (d) S

Q.33.

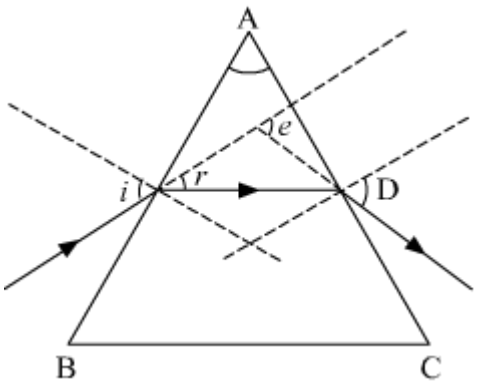

Study the following figure in which a student has marked the angle of incidence (∠i), angle of refraction (∠r), angle of emergence (∠e), angle of prism (∠A) and the angle of deviation (∠D). The correctly marked angles are:

Ans: (a)

(a) ∠A and ∠I (b) ∠A, ∠*i* and ∠*r* (c) ∠A, ∠*i*, ∠*e* and ∠D (d) ∠A, ∠*i*, ∠*r* and ∠D

Q34. What do you observe when you drop a few drops of acetic acid to test tubes containing

(a) Phenolphthalein (b) distilled water (c) universal indicator (d) sodium hydrogen carbonate powder

Ans: Acetic acid is a weak acid. The following changes occur when a few drops of acetic acid are added to the given solutions

(i) Phenolphthalein remains colourless, as acetic acid shows a change in colour in basic substances.

(ii) Acetic acid dissolves in distilled water.

(iii) Acetic acid turns the colour of the universal indicator to pale orange.

(iv) When added to sodium hydrogen carbonate powder, acetic acid causes effervescence because of the evolution of carbon dioxide gas in the process.

$CH_3COOH(aq) + NaHCO_3(s) \rightarrow CH_3COONa(aq) + H_2O(l) + CO_2(\uparrow)$

Q.35

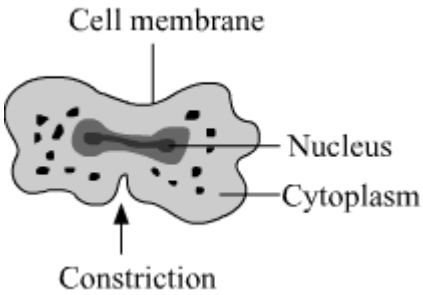

. Draw a labelled diagram to show that particular stage of binary fission in amoeba in which its nucleus elongates and divide into two and a constriction appears in its cell membrane.

JSUNIL TUTORIAL

Q.36. A student focuses the image of a well illuminated distant object on a screen using a convex lens. After that, he gradually moves the object towards the lens and each time focuses its image on the screen by adjusting the lens.

(i) In which direction, towards the screen or away from the screen, does he move the lens?

(ii) What happens to the size of the image? Does it decrease or increase?

(iii) What happens to the image on the screen when he moves the object very close to the lens?

Ans: (i) As the object is moved towards the lens, the image distance increases. Thus, the student moves the lens away from the screen to focus the image.

(ii) The size of the image increases when the object is moved towards the lens.

(iii) When the object is moved very close to the lens, no image is formed on the screen. A virtual image is formed behind the object on the same side of the screen.

JSUNIL TUTORIAL