SUMMETIVE ASSESSMENT - 1, 2016 -17 MATHEMATICS [Code R1481EO]

SECTION-A

1. Find the value of $x^{a-b} \cdot x^{b-c}\, x^{c-a}$

2. Factorize: $125x^3 + y^3$

3. Find measure of angle which is complementary to itself?

4. The point P(a,b) lies in the IV Quadrant. Find which one of a and b is grater?

SECTION-B

5 Write $\frac{3}{13}$ in decimal form and state what kind of decimal expansion does it have?

6. Two salesman make equal sales during the month of August. In month of september, each salesman doubles his sale of the month of August. Compare their sales in September.

7. If x + 1 is a factor of $ax^3 + 2x^2 - x + 3a - 7$ find value of a

8.

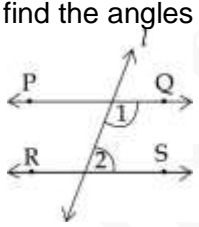

In the figure, two parallel lines PQ and RS are intersected by a transversal *l*. If <1 : < 2 = 3 : 2, find the angles <1 and <2.

9. Plot poin C(- 2 , 4) on the graph paper .and also plot reflection of C in x – axis and y-axis

10.

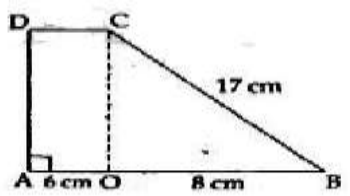

Compute the area of trapezium shown in figure

SECTION-C

11. Represent $\sqrt{11.3}$ on number line

12. if $y - \frac{1}{y} = 9$ find the value of $y^3 - \frac{1}{y^3}$

13.

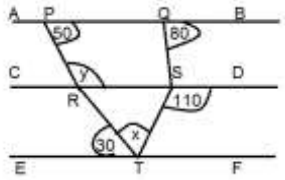

if $x^2 + \frac{1}{x^2} = 98$ find the value of $x^3 + \frac{1}{x^3}$

14.

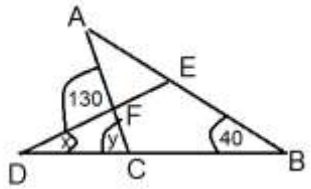

Find the value of $(x-a)^3 + (x-b)^3 + (x-c)^3 - (x-a)(x-b)(x-c)$ *where* $a + b + c = 3x$

15. Prove that bisectors of the pairs of vertically opposite angles are in same straight line?

16.

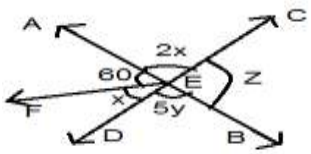

In fig AB II CD II EF find value of $(y - x)(x + y)$

17. In fig, DE ⊥ AB Find the value of x and y

18. if the bisector of the exterior angle C of triangle ABC is Parallel to side AB , Then prove that Δ ABC is an isosceles triangle.

19.In figure AB and CD intersect at point E find the value of x,y and z

20. The base of an isosceles triangle is measure 24 cm and its area is 6o cm2 . Find its perimeter

SECTION-D

21. If x = 4 - $\sqrt{15}$ *find the value of*

$$\left(x+\frac{1}{x}\right)^2 - \left(x-\frac{1}{x}\right)^2$$

22.

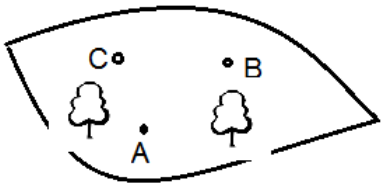

Simplify:

$$\left(\frac{X^b}{X^c}\right)^{b+c-a} \times \left(\frac{X^c}{X^a}\right)^{c+a-b} \times \left(\frac{X^a}{X^b}\right)^{a+b-c}$$

22. if $2^x = 3^y = 6^{-Z}$ *, then prove that* $\frac{1}{x}+\frac{1}{y}+\frac{1}{z} = 0$

23. If x+4 is a factor of polynomial $x^3 - x^2 - 14x + 24$. Find other factors.

24. Divide the polynomial $2x^4 + 5x^3 - 2x^2 + 2x - 4$ *by* $2x + 1$ and verify remainder using reminder theorem.

25. Factorize $\frac{l^3}{m^3}+\frac{m^3}{n^3}+\frac{n^3}{l^3} - 3$

26. If ab + bc + ca = 0 find value of $\frac{1}{a^2-bc} + \frac{1}{b^2-ca} + \frac{1}{c^2-ab}$

27. Three light house tower are made at point A,B and C in the national forest to protect animals from hunters by the forest department as shown in figure. Which value in department exhibiting by making lighthouse towers? How many straight lines can be drawn from A to C. State the Euclid axiom which states the required result? Give one more Postulate.

28. "A square is polygon made up of four line segments, out of which , length of tree line segment are equal to 4th one and all its angles are right angles" using Euclid's axiom/postulate justify that all angles and sides of squares are equal.

28.

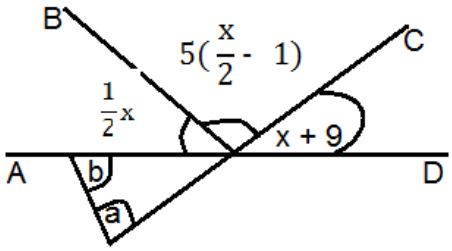

In figure find a + b

29.

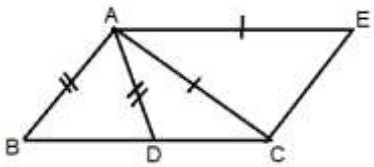

In the given figure , AC = AE and AB = AD and <BAD = <EAC show that BC = DE

Q30. Find the value of $a^3 - 8b^3 - 36ab - 216$ when a = 2b + 6

Q31.

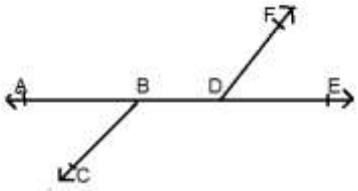

In fig. <ABC = 30^0 , <EDF = (40^0 – y) and <ADF = (13y + 20^0) Show that BC is parallel to DE

Extra:

1. Diagonals PR and SQ of a quadrilateral PQRS meet at O. Prove that PQ + QR + RS + SP < 2(PR + QS)

2. If two parallel lines are intersected by a transversal, prove that the bisectors of two pairs of interior angles encloses a rectangle.

3.

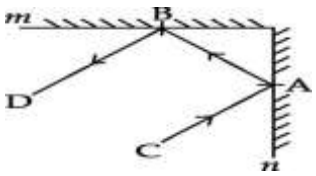

m and *n* are plane mirrors perpendicular to each other. Prove that incident ray CA (to mirror *n*) is parallel to reflected ray (to mirror *m*) BD.